Nome:

Atividades de subtrair

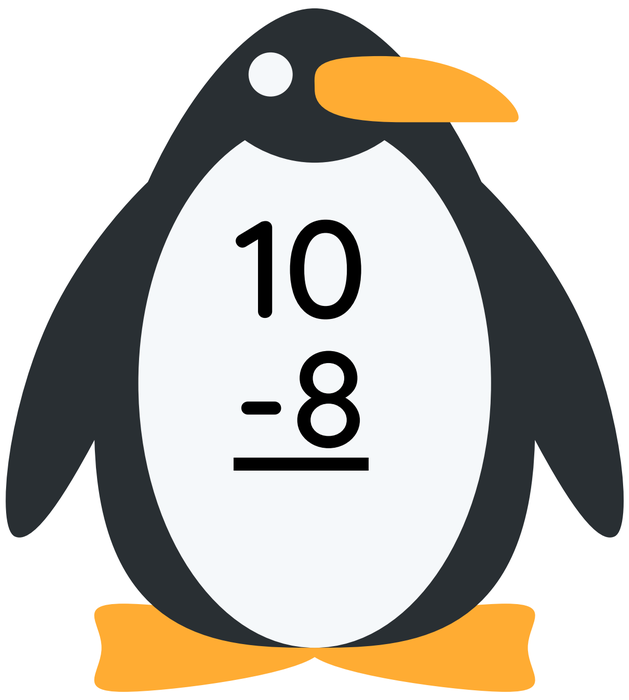

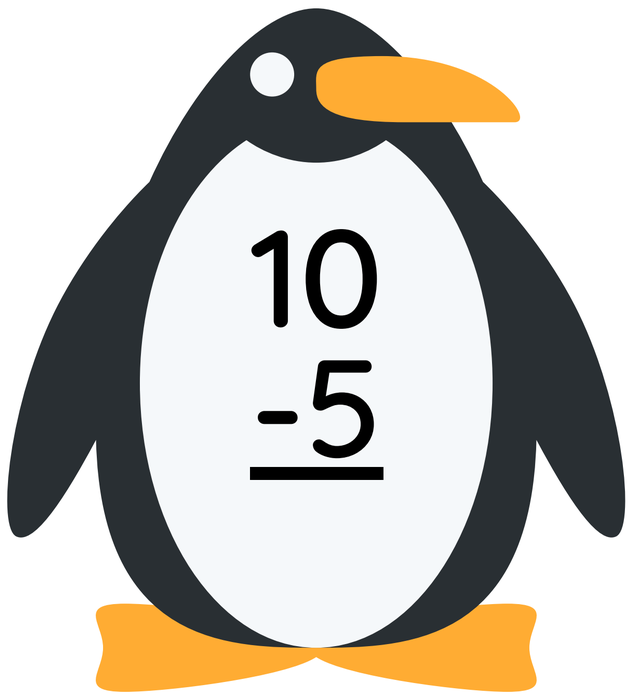

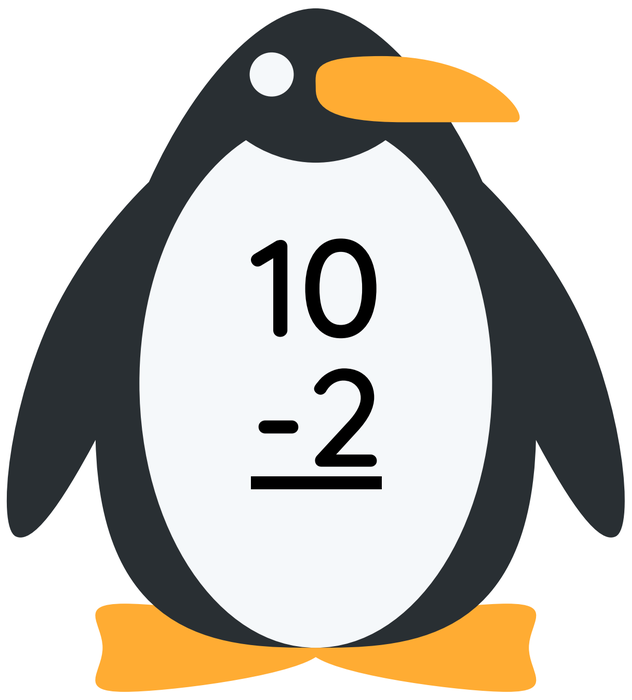

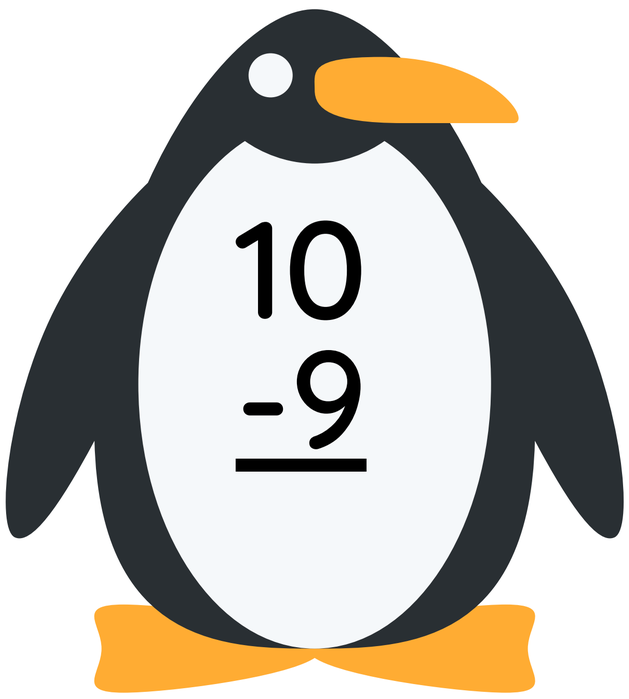

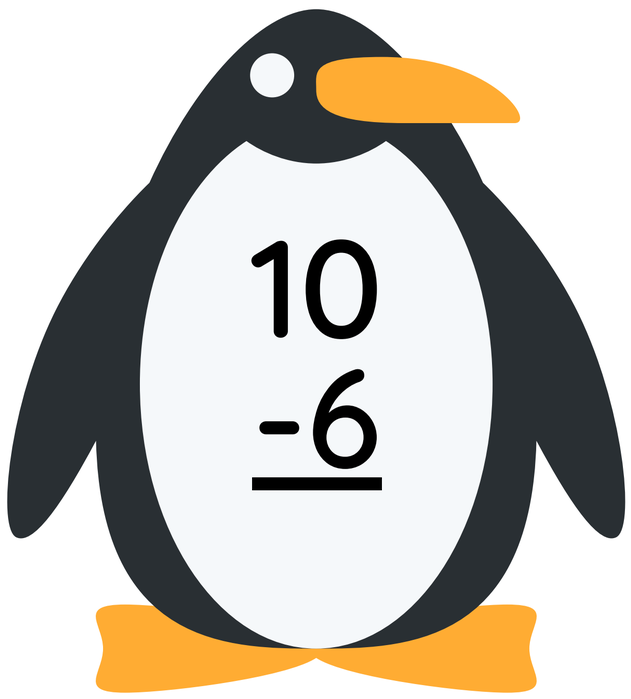

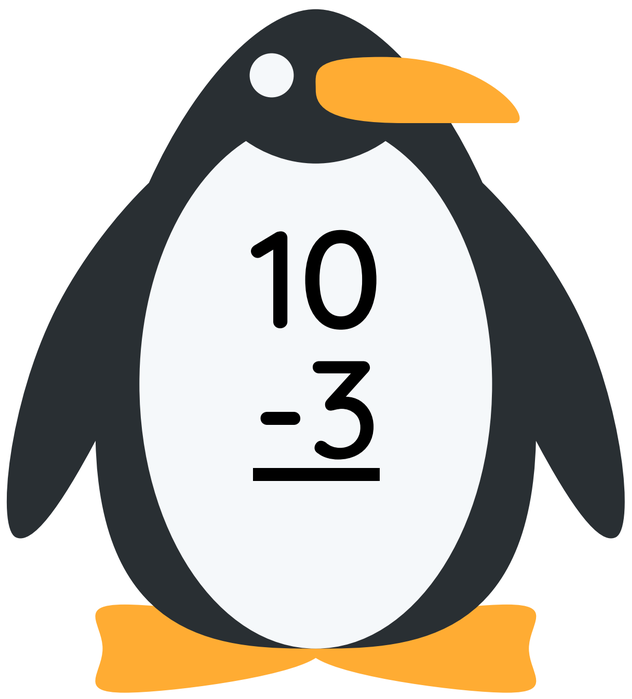

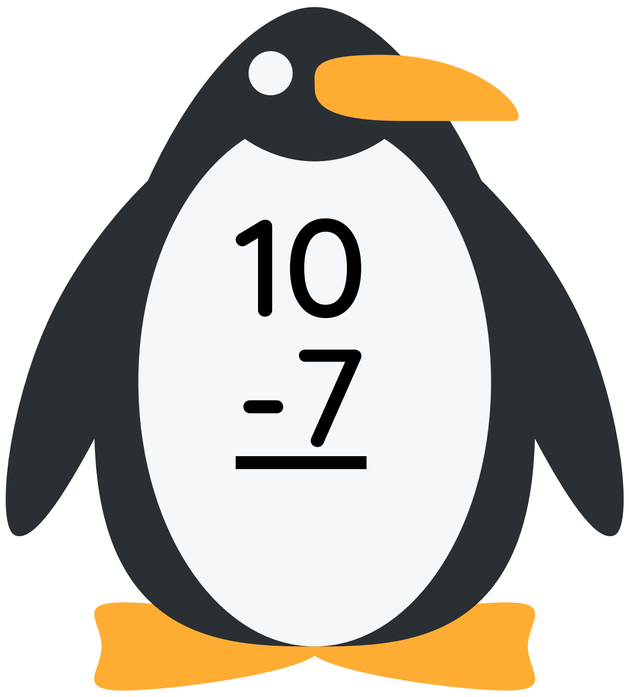

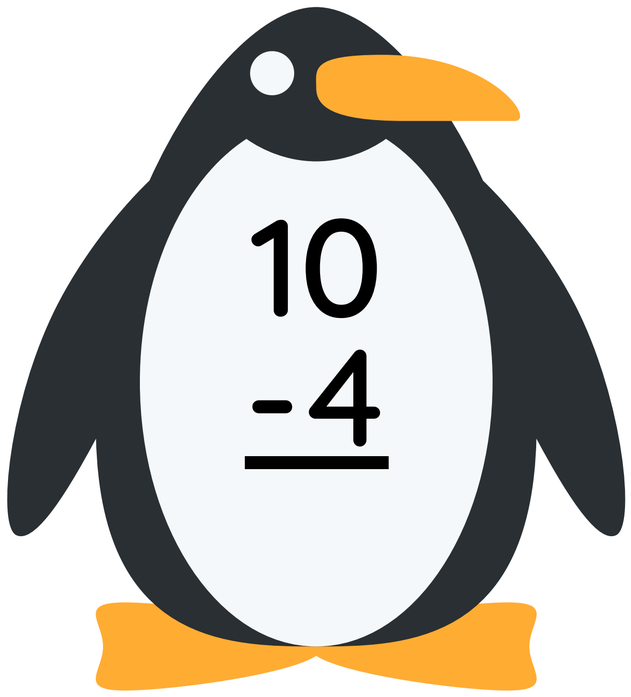

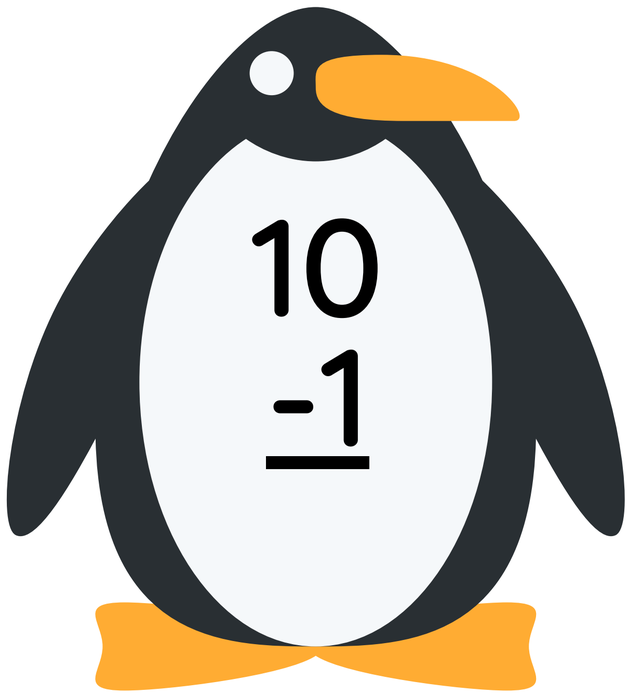

PONTODOCONHECIMENTO.COM

ATIVIDADES DE SUBTRAIR

1. 8 - ☐ = 5
2. 7 - ☐ = 7
3. 9 - ☐ = 3
4. 6 - ☐ = 3
5. 5 - ☐ = 4
6. 8 - ☐ = 2
7. 7 - ☐ = 3
8.

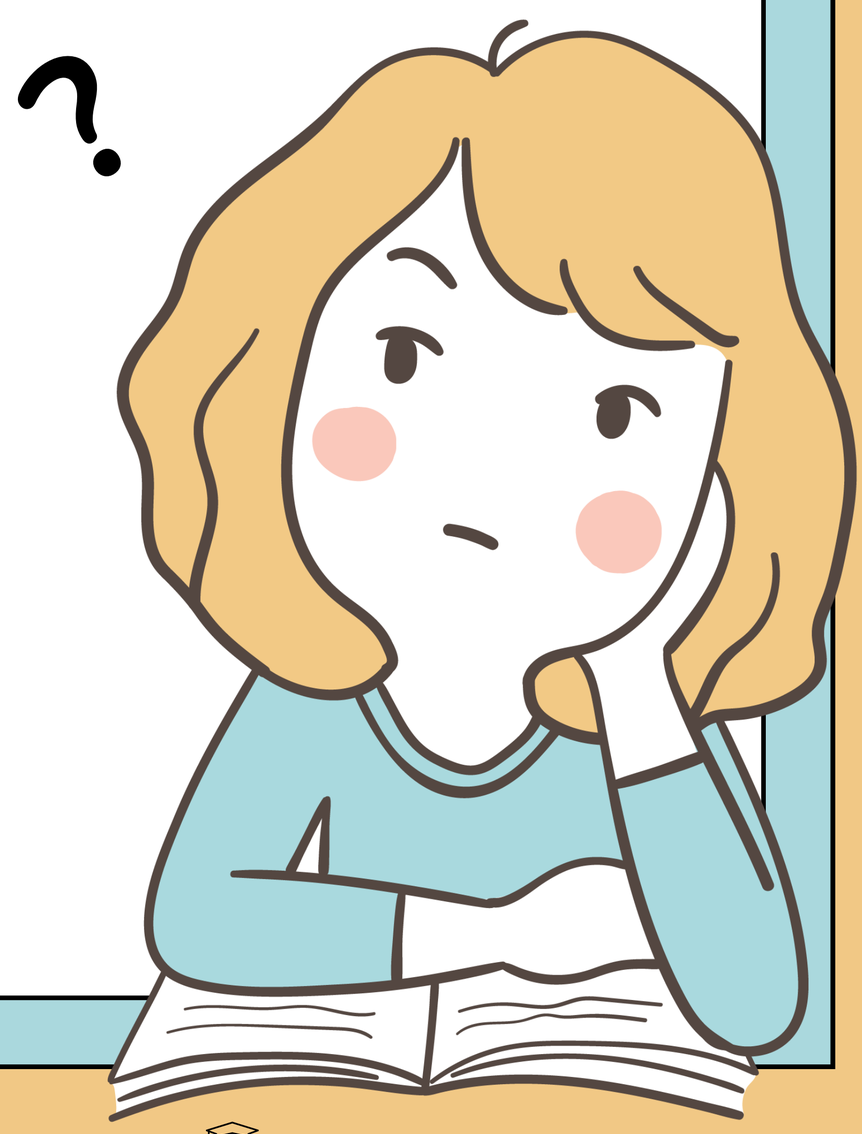

4 - ☐ = 0