NOME:_____

Ligue as frações

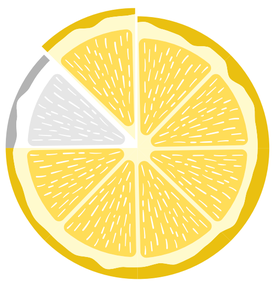

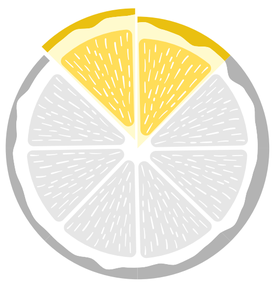

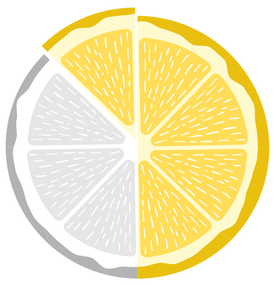

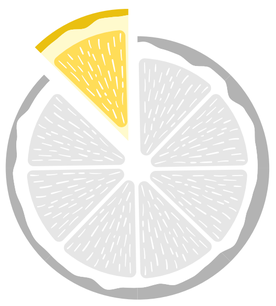

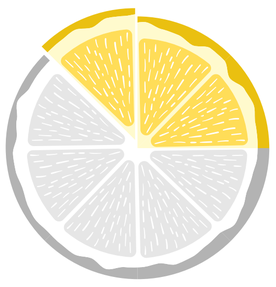

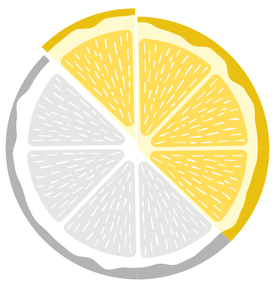

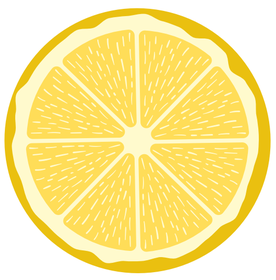

$\frac{1}{8}$

$\frac{3}{8}$

$\frac{1}{4}$

1

$\frac{1}{2}$

$\frac{5}{8}$

$\frac{7}{8}$