ATIVIDADES DE MATEMÁTICA

Nome: Data:

1. Classifique as curvas em abertas ou fechadas.

2	3	4
A) 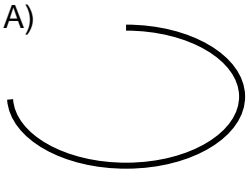	A) 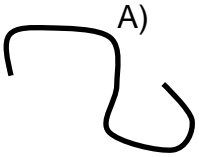	A) 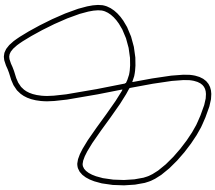
B) 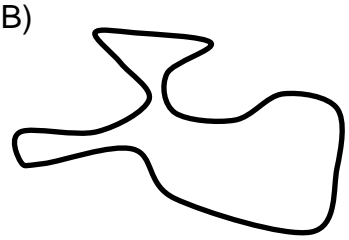	B) 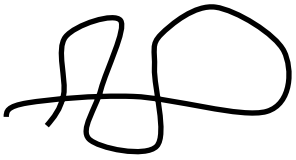	B) 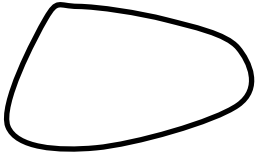
C) 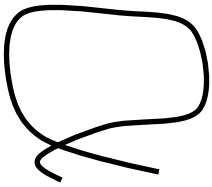	C) 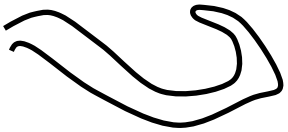	C) 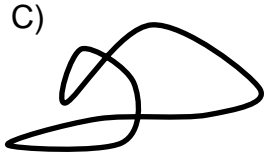
D) 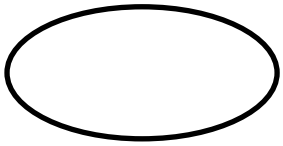	D) 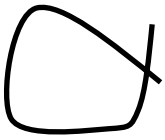	D) 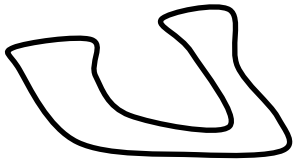
E) 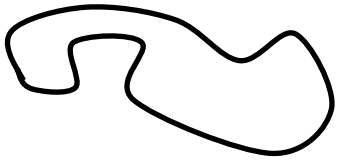	E) 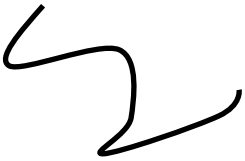	E) 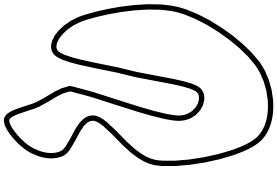
F) 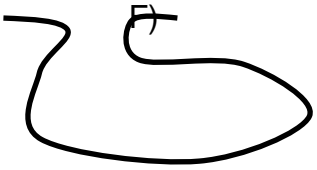	F) 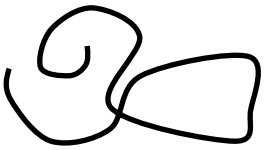	F) 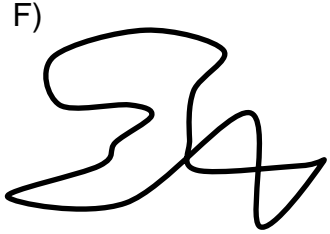
G) 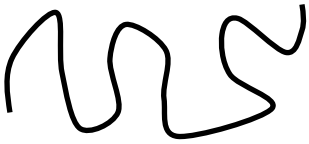	G) 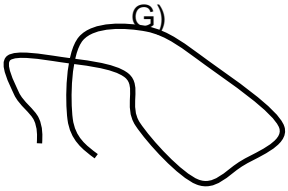	G) 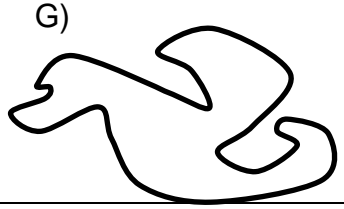

PONTODOCONHECIMENTO.COM

H) 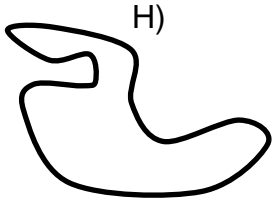	H) 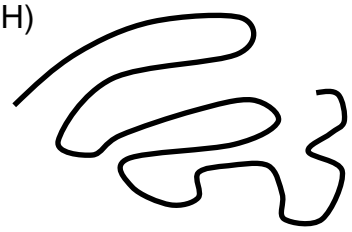	H) 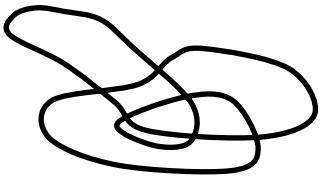

PONTODOCONHECIMENTO.COM